For Velma:

1. Mt. Hood erupted before Mt. Rainier
2. Mt. Hood erupted after Mt. Rainier
3. Mt. Hood and Mt. Rainier erupted at the same time 100%

Mort is stationary relative to the mountains and is at the base of Mt. Hood

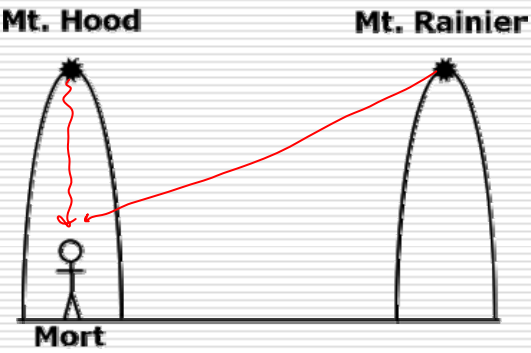

Mort will see:

1. The light from Mt. Hood first. 30%
2. The light from Mt. Rainier first. 5%
3. The light from the 2 volcanoes at the same time 65%

Mort is stationary relative to the mountains and is at the base of Mt. Hood

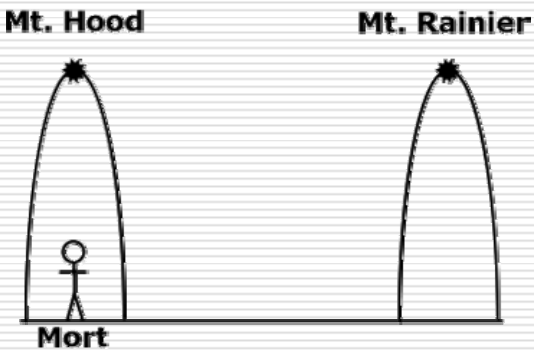

For Mort:

1. Mt. Hood erupted before Mt. Rainier
2. Mt. Hood erupted after Mt. Rainier
3. Mt. Hood and Mt. Rainier erupted at the same time

Mort is stationary relative to the mountains and is at the base of Mt. Hood

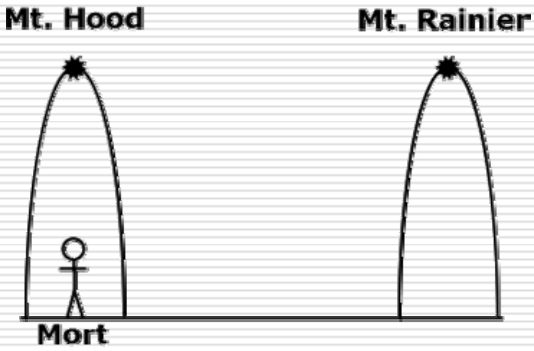

For Mort does the light from the 2 volcanoes reach Velma at the same time?

1. Yes 30%
2. No 50%
3. It depends

Mort is moving to the right at high speed relative to the mountains

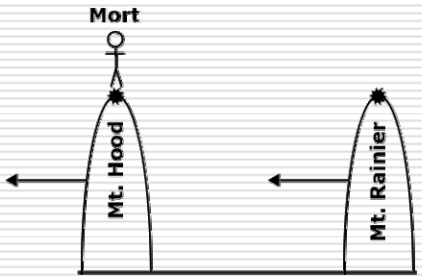

He is just over Mt. Hood when it erupts.

For Mort, does the light from the 2 volcanoes reach Velma at the same time?

1. Yes
2. No ~100%
3. It depends

Mort is moving to the right at high speed relative to the mountains

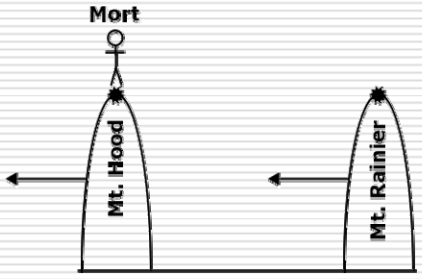

He is just over Mt. Hood when it erupts.

equal split

Mort will see:

1. The light from Mt. Hood first
2. The light from Mt. Rainier first
3. The light from the 2 volcanoes at the same time
4. It depends

Mort is moving to the right at high speed relative to the mountains

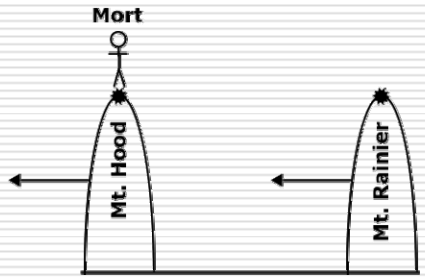

He is just over Mt. Hood when it erupts.

For Mort:

1. Mt. Hood erupted before Mt. Rainier
2. Mt. Hood erupted after Mt. Ranier
3. Mt. Hood and Mt. Rainier erupted at the same time